DC Circuits–Series, Parallel, and Combination Circuits

PURPOSE

- To investigate resistors wired in series and parallel as well as combinations of the two.
- To examine how current behaves at junction points in a circuit and how its flow is influenced by circuit resistances and emfs.
- To study how power is affected by current, voltage, and resistance.
- To study the effect of the internal resistance of a battery on the power available to a circuit.
- To study the behavior of series-parallel combinations of resistors and learn how to analyze them using equivalent resistance.

EQUIPMENT

DC Circuits Apparatus

Pencil

SIMULATION AND TOOLS

Open the DC Circuits Apparatus simulation to do this lab.

EXPLORE THE APPARATUS

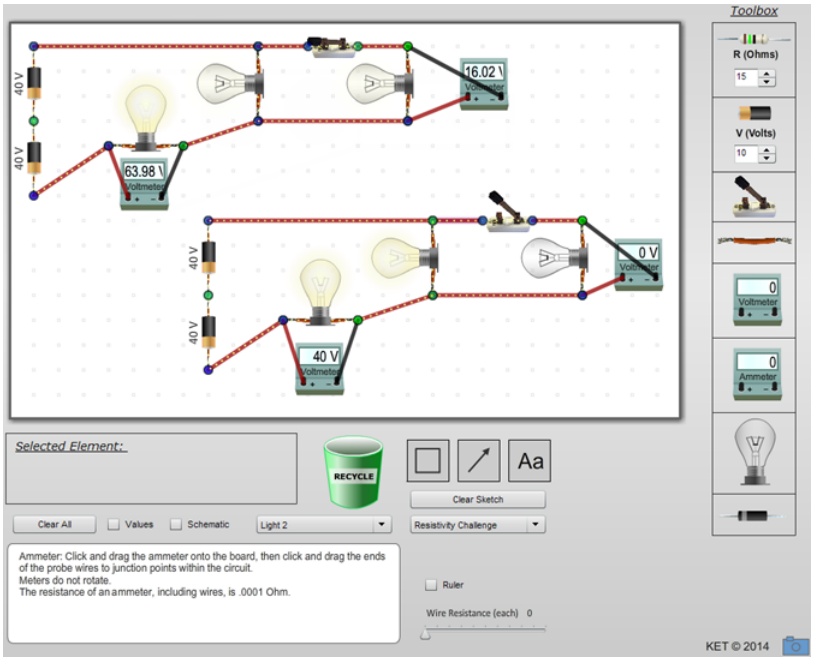

Figure 1: DC Circuits Apparatus

The large blue area with the small dots (circles) is a circuit board where we'll create our circuits.

In the lab toolbox shown in Figure 1, we see our choices of resistors, batteries, switches, wires, voltmeters, ammeters, bulbs, and diodes. Each of the circuit elements can be dragged and dropped onto the circuit board. Give it a try.

1

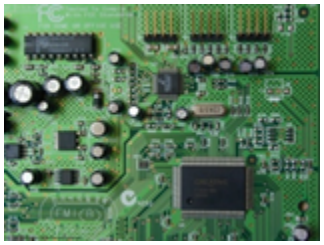

Figure 2: Circuit Board

Drag one of each type of circuit element onto the circuit board.

Notice that they won't go just anywhere. They want their little blue and green ends to attach to the little dots. There's no significance to the dots. They just help us align things in a pleasing way. But the blue and green ends are significant because they are the only place where circuit elements can be connected. For example, the wires are insulated everywhere except at their blue and green ends. The circuit boards in your computer have a similar layout. They have actual holes in them that allow you push the ends of the elements through to solder them to flat wires attached to the bottom of the board.

2 Notice that you have your choice of dragging, stretching/shortening, or rotating each type of element. How do you drag, stretch/shorten, or rotate an element? I'll give you the first one to get you started.

- **a** You drag an element by *clicking on the body of the element and dragging it.*
- **b** You stretch or shorten wires, batteries, and resistors by _____.
- **c** You rotate wires, batteries, and resistors by _____.

3

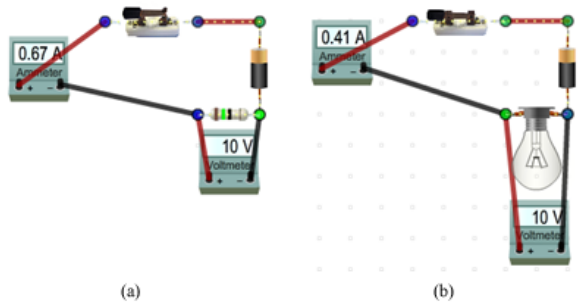

Figure 3: (a) Simple DC Circuit (b) Simple Circuit with Bulb

Let's create your first circuit. Using all but two of the elements on your circuit board, create the circuit in Figure 3a. Use the default 15-Ω resistor and the default 10-V battery.

4 How do you open and close the circuit using the switch?

5 If you click and drag one of the meters, the meter wires disconnect from the circuit. What happens if you hold down the Shift key while clicking and dragging the meter?

6 The (conventional) current is indicated by the little moving dots. According to our definition of current, which end of the battery is the positive end? (black or gold)

©2013-2014 Advanced Instructional Systems, Inc. and Kentucky Educational Television

The current flows out of the positive end of the battery, through the switch, into the positive terminal of the ammeter, and then exits the negative terminal. It then enters a junction or node where most of the current flows through a resistor, but a tiny amount enters the positive terminal of the voltmeter, exits its negative terminal, and rejoins the main flow of the current at a second node. The full current then enters the negative end of the battery. Chemical forces in the battery then move the charges through to the positive terminal where the cycle begins again. (Remember this is a fictitious conventional current. The flow of electrons actually moves in the opposite direction around the circuit.)

7 Without pressing the Shift key, pull the ammeter away from the circuit to disconnect it. Now reconnect it but swap the connections to the circuit. What happens and how do you interpret the meaning of the change? (Just do your best.)

Our digital meters are not damaged by this backwards connection but analog meters (with rotating needles) can be. So as a general practice, care should be taken when attaching meters.

8 Finish this general rule below about how meters are connected.

> The circuit should be wired so that the current enters the _____ terminal of any meter it encounters.

9 Reconnect the ammeter as in Figure 3a.

If you drag the switch, wire, or battery out of the circuit, the current will cease to flow because current will only flow around a *complete circuit*. That is, one with no gaps in it. What about the meters? Experiment a bit to answer the following.

> If you remove the ammeter from the circuit, you find that the current _____. Thus, we know that a current must flow *through* an ammeter. To insert an ammeter into a circuit, the circuit must be opened. The ammeter then fills in the gap created. *An ammeter measures the current flowing through itself.*

10 How about the voltmeter? The current arriving at the junction on the left side of the resistor has a choice of two paths. It can go through the resistor or the voltmeter or both. Remove the

resistor first, then replace it and remove the voltmeter. Look carefully at the current dots and the ammeter each time.

> *A voltmeter is connected across a circuit element.* That is, it's attached to each end of the circuit element. Most of the current flows through the _____ with a negligible amount going through the _____. The smaller the proportion of the current that flows through it, the better the voltmeter.

The meters record currents and voltage drops in the circuit. When you add them to a circuit, this actually makes a small change in the currents and voltages you're interested in measuring. This is the case with any measurement. When you put a cool thermometer into a beaker of hot water, heat flows from the water into the thermometer, thus changing the water's temperature. A good measuring tool reduces these influences as much as possible.

11 Circuit elements are inserted into a circuit to produce certain desired results. Let's see how that works. First, let's record some initial values. Record the initial current and the voltage drop.

12 Now let's replace the resistor with an upside down bulb. Just drag the resistor off to the side. Make room for the bulb by Shift+dragging the voltmeter down a little. Now bring on a bulb, rotate it 180°, and put it where the resistor was. Record your new meter readings with the bulb.

13 That's not much light. Or is it glowing at all? To test, drag the battery away from its contacts and then bring it back. You should see the small change in brightness. We need a "bigger" battery. Click on the battery in the circuit. Below the circuit board, you'll see a text box showing that the battery voltage is 10 V. There is a numeric stepper beside it that you can use to adjust the voltage up to a maximum of 60 V. (Variable voltage batteries don't really exist.) You can also just type in a number, but use the stepper to gradually increase the battery voltage up to 60 V. Just hold down the up arrow and notice the change in brightness (power).

> **NOTE:**
>
> If you set a resistance or voltage value by typing in a number, you must then hit **Enter** to set the new value.

Record your new meter readings with the 60-V battery.

14 OK, that looks better. This bulb seems to be designed for 60 volts. But suppose we'd like to dim it for a romantic dinner. We could switch batteries again, but that would be a nuisance. Let's add a *variable resistor*. (Actually, all our resistors are variable. And variable resistors do exist. You own a lot of them.) Remove the short wire at the top, beside the switch, and replace it with a resistor. Click on the resistor and then increase its resistance using the numeric stepper below the circuit board. You should see the bulb dim.

15 So what's with the numeric steppers in the Toolbox and below the circuit board? The ones in the toolbox preset the voltage or resistance of a battery or resistor that you *then* want to drag

onto the circuit board. The ones below the circuit board change these values for a battery or resistor that you select *on the circuit board* by clicking on it. The ones in the toolbox set the values for a battery or resistor that you will then drag onto the circuit board.

Series and Parallel Circuits

Consider the "life" of an electron in your car's electrical system. Each time it leaves the negative pole of your car battery, it has a bewildering variety of routes to choose from. Just in your radio alone, there are many routes it might take before it returns to the battery. This complex arrangement allows each component of the electrical system to get just the current it needs. The analysis of such complex systems is beyond the scope of an introductory physics class, but many of the principles involved can be discovered using simple batteries, resistors, bulbs, and meters. By observing the brightness (Power = IV) of a simple bulb, we can learn how current and power are distributed in a complex circuit.

The first part of this lab is an exploration. Your goal is to observe and organize your observations into models of the behavior of simple circuits. If you're working with a team, be sure to take turns doing the wiring. Feel free to go off the path. When you do, just be careful to avoid situations where current can flow through a path with little resistance, that is, one where there is no light bulb. Also, save your batteries by opening the circuit whenever you don't really need to see the bulbs glow.

Well, not really. This is a virtual apparatus. You can't hurt it. But in a real circuit, shorting out a battery means you'll have to buy a new *real* one.

PROCEDURE

Please print the worksheet for this lab. You will need this sheet to record your data.

I. Explore Series, Parallel Circuits, and Combination Circuits

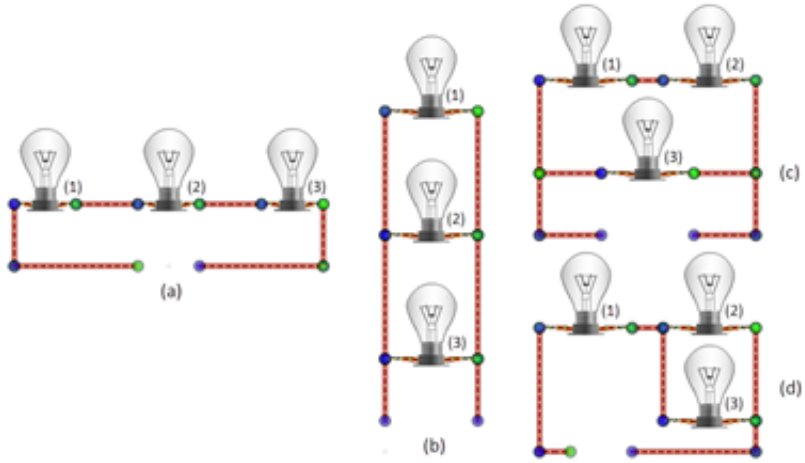

Figure 4: Three Bulbs Arranged Four Ways

Let's explore and see what's ahead. The circuits you'll need, shown in Figure 4, are available in the "Pick a circuit" pull-down menu. Select "Four 3 Bulbs." The gap at the bottom of each circuit will be filled with a battery later.

A. Initial Observations

Let's make some observations. In what follows you'll be guided to make various observations, but you should be sure not to leave it at that. This apparatus provides you the opportunity to explore, develop your own models, and to do your own tests. After this activity, you should never look at a circuit diagram in a book or test and fail to "see" how it would behave.

1 In each circuit in Figure 4, there are either two or three bulbs that are in electrically equivalent situations in that circuit. That is, with a battery (not yet present) in the circuit, they could swap positions with one another with no resulting change in their behavior. Record your predictions for each circuit.

- **a** In circuit (a), the bulbs that are in electrically equivalent situations are _____.
- **b** In circuit (b), the bulbs that are in electrically equivalent situations are _____.
- **c** In circuit (c), the bulbs that are in electrically equivalent situations are _____.
- **d** In circuit (d), the bulbs that are in electrically equivalent situations are _____.

2 Add 60-V batteries to circuit (a)–(d) in the gaps provided. The quickest way to create a 60-V battery is to adjust the selector under the battery in the Toolbox to sixty and then drag a battery to each of the circuits. Remember, the selectors in the Toolbox set the values for any resistor or battery that you subsequently drag onto the circuit board. The selector in the Selected Element box adjusts the value of the currently selected (glowing) resistor or battery.

You can clearly see that all the bulbs in circuits (b) and (c) are illuminated, but what about circuits (a) and (d)? Drag the battery in circuit (a) into and out of the circuit to confirm that the bulbs are slightly illuminated. Do the same for (d). Bulbs 2 and 3 in circuit (d) are pretty dim, but they're definitely on. The brightness of a bulb is an indication of the rate at which electrical energy is being converted to light energy. Heat is also generated in varying amounts depending on the efficiency of the bulb. The total rate at which the bulb is converting electric energy to light and heat is the power at which the bulb is operating. Newer bulb standards are designed to reduce the heat energy part of this equation. Could this mean the doom of the "Easy Bake Oven?"

$$\text{Power} = \frac{\text{Energy}}{\text{Time}} \tag{1}$$

Hopefully you selected 1, 2, and 3 in questions 1a and 1b and pairs in questions 1c and 1d.

3 For the ranking questions that follow, answer by using one of the symbols $<$, $>$, or $=$ in each space.

- **a** How does the power dissipated (indicated by the brightness) of each bulb in circuit (a) compare?

  P_{a1} _____ P_{a2} _____ P_{a3}
- **b** How does the power dissipated (indicated by the brightness) of each bulb in circuit (b) compare?

  P_{b1} _____ P_{b2} _____ P_{b1}

©2013-2014 Advanced Instructional Systems, Inc. and Kentucky Educational Television

c How does the power dissipated (indicated by the brightness) of each bulb in circuit (c) compare?

P_{c1} _____ P_{c2} _____ P_{c3}

d How does the power dissipated (indicated by the brightness) of each bulb in circuit (d) compare?

P_{d1} _____ P_{d2} _____ P_{d3}

We can calculate the power dissipated in terms of the *current through a bulb*, I, the *resistance of a bulb*, R, and *potential difference across a bulb*, V.

$$P = IV = I^2R = \frac{V^2}{R} \tag{2}$$

From the similarities and differences in the brightnesses of the bulbs, it would appear that there must be significant differences in the currents and voltages in these circuits. Since all four circuits are made of identical components, it appears that their arrangement is key to their electrical behavior.

4 We'll now replace our identical bulbs with resistors of three different resistances. Using the bulb numbering scheme from Figure 4, replace the bulbs as follows. That is, replace each bulb labeled (1) with a 20-Ω resistor, etc.

Bulb 1 → 20-Ω resistor 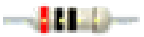 (Red – Black – Black)

Bulb 2 → 30-Ω resistor 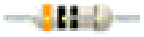 (Orange – Black – Black)

Bulb 3 → 60-Ω resistor 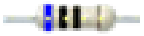 (Blue – Black – Black)

NOTES:

1 Ask your teacher if you are required to know resistor color codes. We won't address them further in this lab.

2 Turn on "Values" and "Schematic" for alternate views. Leaving "Values" on is recommended.

3 Don't forget to hit **Enter** after typing in numeric values.

4 Please recycle your bulbs. ♻

Be sure that all circuits are complete as evidenced by current flowing. You'll sometimes need to stretch the resistors.

©2013-2014 Advanced Instructional Systems, Inc. and Kentucky Educational Television

B. Current

We'll first explore how the currents are determined by the circuit structure. We'll rely on the little moving current dots as an indicator of current flow. They're not perfect, but they do give a pretty good idea of what's happening. Their speed is proportional to the current through them.

1 How does the current **through** each resistor in circuit (a) compare? (Use the current dots as a guide.)

I_{a1} _____ I_{a2} _____ I_{a3}

2 How does the current **through** each resistor in circuit (b) compare? (Use the current dots as a guide.)

I_{b1} _____ I_{b2} _____ I_{b3}

3 How does the current **through** a resistor in circuit (a) compare to one in circuit (b)? (Use the current dots as a guide.)

$I_{\text{a1,2,3}}$ _____ $I_{\text{b1,2,3}}$

4 From equation 2, specifically, $P = I^2R$, you should see the reason for the large difference in the brightnesses of the bulbs in the two original bulb circuits. More current through a resistor or bulb means that it will dissipate more power. That is, more energy per time is converted to heat and light.

There's another thing that's different about the currents in circuits (a) and (b).

5 How does the current flowing **through the battery** in circuit (a) compare to the current **through the battery** in circuit (b)?

$I_{\text{battery a}}$ _____ $I_{\text{battery b}}$

6 How does the current **through the battery** in circuit (a) compare to the current **through a resistor** in (a)?

$I_{\text{battery a}}$ _____ $I_{\text{resistor a}}$

7 How does the current **through the battery** in circuit (b) compare to the current **through a resistor** in (b)?

$I_{\text{battery b}}$ _____ $I_{\text{resistor b}}$

From equation 2, specifically, $P = IV$, you should see the price you pay for the bright bulbs in our original bulb circuit (b). The larger current will discharge the battery more quickly. Since the battery chemistry limits the total amount of charge that it can provide, the larger current will use up this charge in a shorter time ($q = It$) in circuit (b).

Hopefully you observed that the current is the same throughout circuit (a). So,

$$I_{\text{battery a}} = I_{\text{resistor 1a}} = I_{\text{resistor 2a}} = I_{\text{resistor 3a}}.$$

This is the nature of a **series circuit**.

©2013-2014 Advanced Instructional Systems, Inc. and Kentucky Educational Television

When circuit elements between two points are connected end to end with no branching, as in circuit (a), the current through each element is the same. This is called a **series circuit**.

8 Something entirely different is happening in circuit (b). Notice the current flowing up the left side of the circuit. Using our ranking system, we might say

I_{battery} _____ $I_{\text{bottom left wire}}$ _____ $I_{\text{middle left wire}}$ _____ $I_{\text{top left wire}}$.

9 So a relatively large current flows through the battery and part of it branches off to pass through each bulb. Let's improve on our simple "follow the current dots" estimation of the current by adding some meters and take some actual data for both circuits.

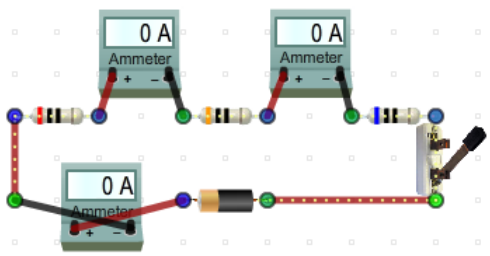

Figure 5: Current in Series

Edit circuit (a) to add three ammeters and a switch as shown in Figure 5. You may want to use the check boxes to turn on the "Values" of the resistors and batteries. Also, "Schematic" mode will help get you accustomed to circuit diagrams. But the pictorial view is a bit nicer to look at.

By the way, please try not to get attached to the meters. Their little flailing arms are right up there with cat videos but don't let them entice you to hook them up to every little node they pass. If you find yourself using terms like "adorable" just drag a few of them straight to the trash to desensitize yourself.

10 Close the switch and record the currents.

While the ammeters are not directly measuring the current within the resistors, if the current flowing into one end of a resistor is the same as the current flowing out the other end it would be hard to explain how the current, the number charges per second, could be different within the resistor. Otherwise the law of conservation of charge would be violated. So the statement about the nature of the series circuit above seems to hold true for this series circuit.

11

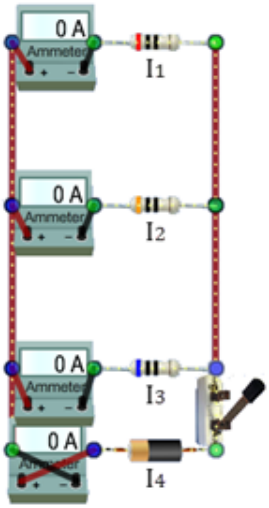

Figure 6: Current in Parallel

Making similar measurements in our parallel circuit (b) requires a bit more reorganization. Let's measure the current leaving the battery as well as the current through each bulb. We'll do this by dragging all three vertical wires on the left by two grid spaces to the left, and then insert ammeters in the gaps. We'll also replace the bottom right wire with an open switch.

©2013-2014 Advanced Instructional Systems, Inc. and Kentucky Educational Television

12 Close the switch and record the currents.

13 Based on these readings, what appears to be the relationship between the battery current and the currents in the resistors?

14 How about the currents in vertical side wires I_{bot}, I_{mid}, and I_{top} in Figure 7? Since I_{bot} is the same as I_4, we know that the current in the bottom left wire is 6 A. Enter that value in the blank under "I_{bot} =" in Figure 7.

15 You also know that the current in resistor 3 is 1 A. Record that value as I_3 in Figure 7. How could you calculate the current I_{mid}? Look at the moving dot current animation in each wire. Formulate a statement about the currents flowing into and out of a junction point (blue or green dot) such as the one to the left of resistor 3. Use words like "total," "into," "out of," and "sum of."

16 Use your statement to calculate I_{mid} and I_{top}. Show your calculations. Use $I_{1\text{–}4}$ from Figure 6 for the bulb currents.

Feel free to insert some meters to test and possibly revise your statement and calculations.

©2013-2014 Advanced Instructional Systems, Inc. and Kentucky Educational Television

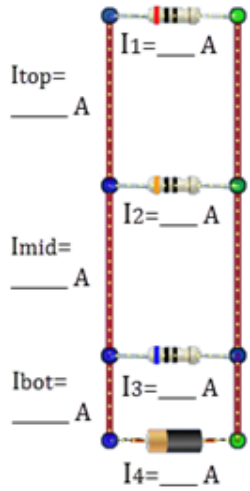

Figure 7: Current Readings

So the fundamental statement about the current in a circuit like (b) is

$$I_{\text{battery b}} = I_1 + I_2 + I_3.$$

This is the nature of a **parallel circuit**.

> When multiple paths exist between two points in a circuit, as in circuit (b), the current divides at the first point and then recombines at the later point. This is called a **parallel circuit**. The current at the entering and exit points equals the sum of the currents in the branches.

You now know equations describing the current flowing in series and parallel circuits:

$$I_{\text{s}} = I_1 = I_2 = I_3 \quad \text{Series Current} \tag{3}$$

$$I_{\text{p}} = I_1 + I_2 + I_3 \quad \text{Parallel Current} \tag{4}$$

where I_{s} or I_{p} is the current flowing into or out of the series or parallel section of the circuit and $I_{1\text{–}3}$ are the currents in the three resistors.

You've also (hopefully) created **Kirchhoff's Point Rule** describing the current flow at a point in a circuit.

KIRCHOFF'S POINT RULE:

The total current flowing into a point equals the total current flowing out of the point.

or

$\Sigma I_{\text{point}} = 0$ where currents in are positive and currents out are negative.

We use the term "point" to refer to the collection of points along a conductor that are at the same potential. The wires in a typical circuit generally have resistances that are so small relative to the other circuit elements that we can assume a negligible voltage change as currents flow through them.

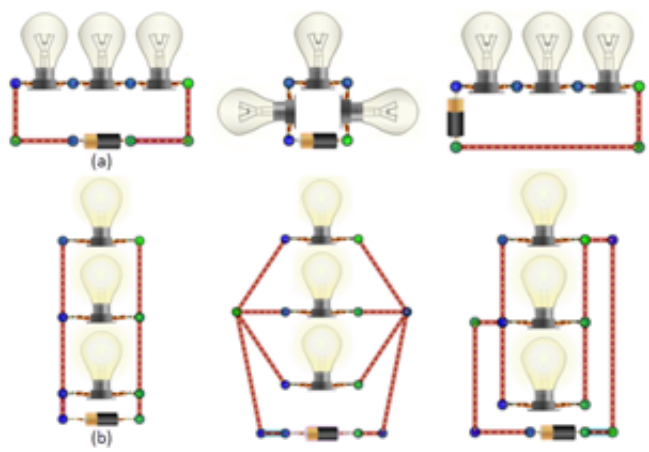

Figure 8: Equivalent Circuits

So, in Figure 8a, all the wire between the + battery terminal and the left end of the left bulb is one point electrically. Likewise, the right side is another equipotential "point." In Figure 8b, the left vertical section of wire is one "point" and the right section is another "point."

Figure 8 shows three equivalent versions of series circuit (a) and three for parallel circuit (b). Regardless of how they look, all three versions of each type of circuit are equivalent. It's just that the "points" are more or less elaborate in different versions. We generally draw circuits as simply as possible.

There are a couple more observations we need to make about series and parallel circuits before we move on to voltages.

17 What about removing a resistor from a circuit? Suppose you removed resistor 2 from each circuit? Try it

18 The resistors in circuit (a) are connected in *series*. The resistors in circuit (b) are connected in *parallel*. Make a general statement about the effect of removing a bulb from each type of circuit. Specifically, what happens to the current through the remaining bulbs?

C. Voltage

Your results above should have confirmed that power increases with current. What about voltage? The "V" terms in equation 2 represent the **voltage drop** across a bulb or **voltage increase** across a battery. So we can now relate power dissipation by our resistors to voltage just as we did with current.

$$P = IV = I^2R = \frac{V^2}{R}$$

We don't have anything corresponding to the moving current dots to visually represent voltage changes so we'll need to start right away with voltmeters. Unlike ammeters, voltmeters don't require that you open a circuit to add them. Since they're simpler to work with, we'll look at both series and parallel circuits at the same time.

1 Starting over with the "Four 3 bulbs" circuit, rebuild the series circuit (a) and the parallel circuit (b) by replacing bulbs 1–3 with 20 Ω, 30 Ω, and 60 Ω, as you did earlier. **Be sure to leave the switches open**. (You'll have to switch to another circuit and then back to "Four 3 bulbs.")

2

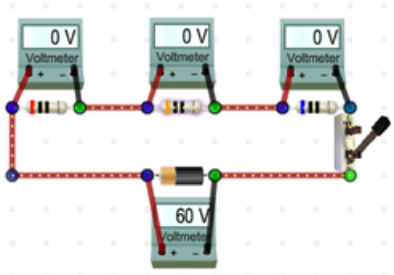

Figure 9: Voltage in Series

<u>HOOKUP HINT</u>:

Adding voltmeters is simple. Since they measure the change in voltage from one point to another, you'll need to attach one probe wire to each end of the resistor or battery you want to measure. The red wire will always connect to the end of the circuit element "closest" to the positive end of the battery. Figure 9 should help you see what that means.

If you drag a meter until it grabs the correct contacts and then Shift+drag the meter to where you want it, you'll be done in no time.

3 In your investigation of current, you found the current to be the same everywhere in the series circuit. For the parallel circuit, the battery current equaled the sum of the currents in the three branches. What similar statement do you think will apply with voltages? How do you think the battery voltage will be related to the resistor voltage drops in each type of circuit? Make a statement about each type of circuit below. Use words like "total," "across," and "sum of."

4

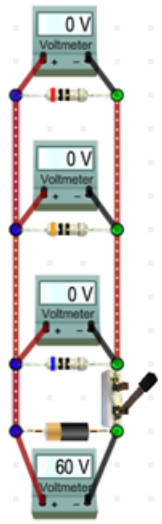

Figure 10: Voltage in Parallel

Based on your statement, make a prediction *before closing the switches*. Above or below each voltmeter in Figures 9 and 10, write the approximate voltage reading you expect to find on that meter.

5 OK, close the switches. How'd you do?

We now have current and voltage equations for series and parallel circuits.

	Series		*Parallel*	
Current	$I = I_1 = I_2 = I_3$		$I = I_1 + I_2 + I_3$	
Voltage	$V = V_1 + V_2 + V_3$	(5)	$V = V_1 = V_2 = V_3$	(6)

Notice that the equations are similar. The + and = signs are just swapped. If you look back at the behavior of the circuits, it should be very easy to see why they behave this way. This should also help you to remember these equations.

How about circuits (c) and (d)? Neither of these is simply a series or parallel circuit. Each of these contains a section of its circuitry that is either series or parallel.

6 In circuit (c), bulbs _____ and _____ are connected in _____, and this pair is connected in _____ with bulb _____.

7 In circuit (d), bulbs _____ and _____ are connected in _____, and this pair is connected in _____ with bulb _____.

D. Resistance

In both the series and parallel circuits you've been working with, the individual resistances and battery voltages have been the same. But the result, the power dissipation by the individual resistors and bulbs, has been very different. Somehow the *arrangement* of the resistors in the two circuits has influenced the current flowing through them and the voltage drops across them.

1

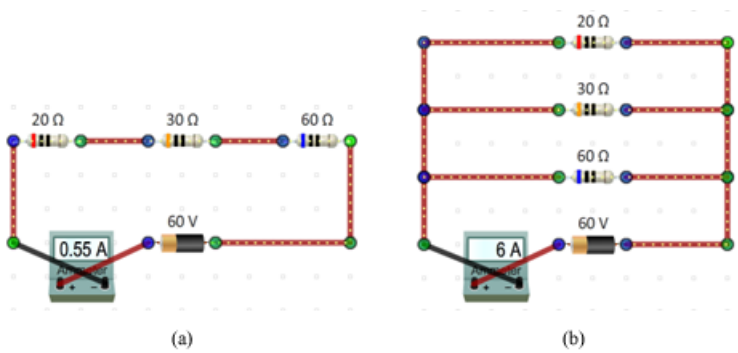

Figure 11: (a) Resistance in Series (b) Resistance in Parallel

Clear the circuit board and build the circuits shown in Figure 11. Leave the bottom third of the circuit board empty for later use.

In circuits 11a and 11b, you have a series and a parallel circuit made with identical parts. In each case a battery maintains a 60-V potential difference across a group of three resistors. Clearly, the currents through the batteries are very different in these circuits. You might say that from the battery's point of view, there is effectively a different resistance in each circuit.

We say that each circuit has a different *equivalent resistance*, R_{eq}.

> The *equivalent resistance*, R_{eq}, is the single resistance that could replace a group of resistors and leave the rest of the circuit unaffected.

There are two ways of finding out the equivalent resistance of each circuit—experimentally and mathematically. We'll start with the experimental approach.

2

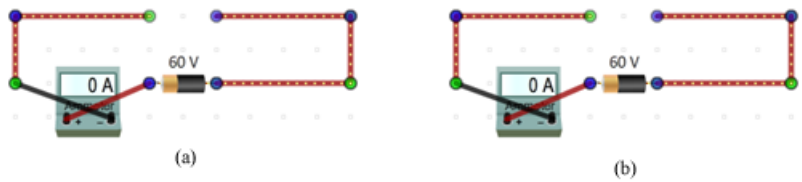

Figure 12: Equivalent Resistance

Add the identical circuits 12a and 12b below the first pair of circuits.

3 For each 3-resistor circuit in Figure 11, we want to find a single resistor that will result in the same current flowing through the battery when we place it in the matching circuit in Figure 12. That is, the current through the battery would be the same, 0.55 A, in Circuits 11(a) and 11(b). And the same current, 6 A, would flow through the battery in Circuits 12(a) and 12(b).

4 Where should we start? We have a 20, a 30, and a 60. Let's try the average resistance, 36.7 Ω. Place a 36.7-Ω resistor in each circuit in Figure 12.

5 Clearly this is not the "Goldilocks" resistance for either circuit. It was too small for the series circuit and too large for the parallel circuit. You should be able to use the resistance adjustment tool below the circuit board to adjust each resistor in Figure 12 until you return to the current flowing in the matching circuit from Figure 11. Record their values.

Your experimental answer for the series circuit probably seems reasonable. Adding more resistors should add more total resistance. So, for a series circuit, the equivalent resistance would be

$$R_{\text{eq}} = R_1 + R_2 + R_3. \tag{7}$$

But in the parallel circuit, it seems to work in the other direction. One favorite analogy is with grocery store checkout lines. The checkout is the resistance to the flow of shoppers. You never add more checkout lanes in series! Well, at certain times of the year—Girl Scout cookie sales, etc.

But we do like to see more checkout lanes in parallel. Clearly, doubling the number of checkouts in parallel would halve the resistance to shopper flow. But why do you get exactly 10 Ω for your R_{eq} in parallel?

If Circuits 11(b) and 12(b) are equivalent, the current through the battery, I_{b}, in each circuit must be the same. In Circuit 12(b) this current is given by

$$I_{\text{b}} = \frac{V_{\text{b}}}{R_{\text{eq}}}, \text{where } V_{\text{b}} \text{ is the battery voltage.}$$

From equation 4, we know that the current, I_{b}, in Circuit 11(b) must be

$$I_{\text{b}} = I_{20\,\Omega} + I_{30\,\Omega} + I_{60\,\Omega}.$$

From equation 6, we know that the voltage across each parallel resistor is V_{b}. So from Ohm's Law, we can write the currents in the individual branches as

$$I_{20\,\Omega} = \frac{V_{\mathrm{b}}}{20\,\Omega}, \text{ and } I_{30\,\Omega} = \frac{V_{\mathrm{b}}}{30\,\Omega}, \text{ and so on.}$$

Thus, for Circuit 11(b) we have

$$I_{\mathrm{b}} = I_{20\,\Omega} + I_{30\,\Omega} + I_{60\,\Omega} = \frac{V_{\mathrm{b}}}{20\,\Omega} + \frac{V_{\mathrm{b}}}{30\,\Omega} + \frac{V_{\mathrm{b}}}{60\,\Omega}.$$

Combining our equations for I_{b} in Circuits 11(b) and 12(b), we have

$$\frac{V_{\mathrm{b}}}{R_{\mathrm{eq}}} = \frac{V_{\mathrm{b}}}{20\,\Omega} + \frac{V_{\mathrm{b}}}{30\,\Omega} + \frac{V_{\mathrm{b}}}{60\,\Omega}.$$

Dividing each term by V_{b}, we have

$$\frac{1}{R_{\mathrm{eq}}} = \frac{1}{20\,\Omega} + \frac{1}{30\,\Omega} + \frac{1}{60\,\Omega} = \frac{1}{10\,\Omega},$$

so $R_{\mathrm{eq}} = 10\ \Omega$ as we found experimentally!

We can now complete our chart of series and parallel relationships.

	Series	*Parallel*
Current	$I = I_1 = I_2 = I_3$	$I = I_1 + I_2 + I_3$
Voltage	$V = V_1 + V_2 + V_3$	$V = V_1 = V_2 = V_3$
Resistance	$R_{\mathrm{eq}} = R_1 + R_2 + R_3$ (7)	$\frac{1}{R_{\mathrm{eq}}} = \frac{1}{R_1} + \frac{1}{R_2} + \frac{1}{R_3}$ (8)

II. Case Studies with Series, Parallel, and Combination Circuits; Power

We'll now look at a few situations involving simple circuits.

A. Internal Resistance, Terminal Voltage, and "Dead Batteries"

Everyone is familiar with the gradual dimming of a flashlight over time. Is this some sort of design feature to alert you when it's time to replace the batteries, or recharge them if they're rechargeable?

1

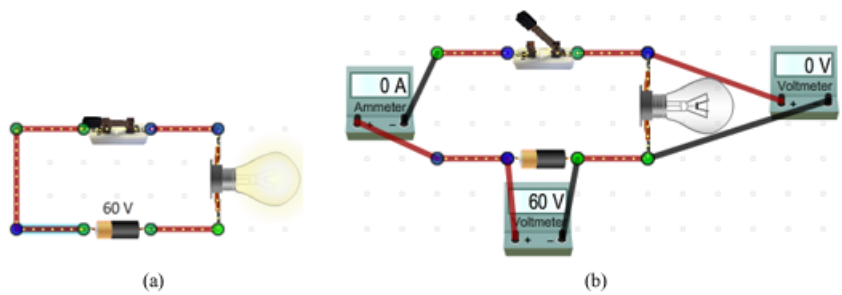

Figure 13: A Flashlight

Go ahead and build yourself a flashlight. Use a 60-V battery and don't forget the switch. No peeking at the figures! (Note: flashlights generally run on three to six volts. Ours are industrial strength.)

Adjust your flashlight to look something like Figure 13a. Hey! Don't laugh. When the headlight switch on my 1972 Mercury Capri ("The Sexy European") fell apart, I replaced it with a ceramic switch exactly like the one we're using to operate our flashlight. When I sold the car, the guy who bought it considered it an "interesting feature." And the blocks the car was sitting on kept the tires in top condition!

2 Let's take our flashlight's "vitals." Add meters as shown in Figure 13b. Turn on your flashlight.

3 In Table 1, record the circuit current, I, the bulb voltage, V_{bulb}, and the battery emf, $\mathcal{E}$.

4 Leave your flashlight on and (pretend to) go for a long walk—two or three hours at least.

5 OK, let's see how it's doing. Record your new readings in the "Later" row of Table 1.

You've built the ideal flashlight. (If it was real, you'd be rich.) A real battery is made up of more than just a couple of electrodes and an electrolyte. As soon as it's made it begins to deteriorate, with new, undesirable materials created by the reactions that make the battery function. These materials generally resist the flow of current through the battery, providing *internal resistance*. When you turn on the flashlight the rate of buildup of these materials rapidly increases. Let's add some R_{int} to our flashlight.

6

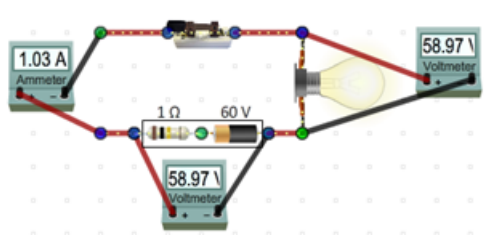

Figure 14: Internal Resistance of a Battery

Edit your figure to add a 1-Ω resistor in series with the battery as shown in Figure 14.

7 The 1-Ω resistor represents the initial internal resistance of the new battery. It acts like a resistance in series with an ideal battery, but it can't really be separated from the battery since it's the materials that make up the battery that are resisting the current.

Current passing through the battery is increased in voltage by the value of the emf and decreased by an amount IR_{int}. The net voltage change is referred to as the terminal voltage, V_{t}, which is given by equation 9.

$$V_{\text{t}} = \text{emf} - IR_{\text{int}} \tag{9}$$

The voltmeter in Figure 14 is measuring the terminal voltage. Note that the emf is fairly constant at 60 V, but the terminal voltage, which is what is available for use by the circuit, decreases as the current increases.

A second resistance in the circuit is the bulb resistance. So our realistic flashlight behaves like an ideal battery in series with two resistors. But it's actually more complex than that, as you'll see.

Let's see how the power provided by the battery is being used in the flashlight at this point. To find the power dissipated by the bulb and by the internal resistance, we need to measure the current, I, through the circuit, which is the same everywhere since everything is in series.

8 With the internal resistance set to 1 Ω, record the circuit current, I, the emf, the terminal voltage, V_{t}, and the voltage drop across the bulb, V_{bulb}, in Table 2.

9 Using equation 2, calculate the following power values. Record these values in Table 3.

- **a** Calculate P_{emf}, the power provided by the battery emf, using the circuit current and the emf.
- **b** Calculate P_{ir}, the power dissipated by the internal resistance, using the circuit current and the internal resistance of the battery.
- **c** Calculate P_{bulb}, the power dissipated by the bulb, using the circuit current and the voltage drop across the bulb.
- **d** Leave R_{bulb} empty for now.
- **e** Calculate the efficiency of this flashlight by calculating the percentage of the power supplied by the battery that's delivered by the bulb as *heat and light*.
  Efficiency $= \left(\dfrac{P_{\text{output by bulb}}}{P_{\text{provided by the battery emf}}} \right) \times 100\%$.

$$P = IV = I^2R = \frac{V^2}{R}$$

10 Show your three power calculations and the efficiency calculation.

Note the total change in voltage around the loop. As given by Kirchhoff's Voltage (Loop) Rule, the total change must be zero.

KIRCHOFF'S LOOP RULE:

Around any closed-circuit loop, the sum of the voltage drops equals the sum of the voltage rises.

For our circuit,

$$\text{emf} - V_{\text{ir}} - V_{\text{bulb}} = 0 \text{ or}$$

$$\text{emf} - IR_{\text{ir}} - V_{\text{bulb}} = 0.$$

$$60.00 \text{ V} - (1.03 \text{ A})(1.00\ \Omega) - 58.97 \text{ V} = 0.$$

Subtracting the battery's internal voltage drop, V_{ir}, reflects the internal voltage loss that's not available to the external circuit that the battery is powering. It's going to get worse!

When we turned on our ideal flashlight, we "took a walk" and found that no harm was done. We all know that that's not how it works. What really happens is that you can't find your way back to the campsite, or you have to call Triple-A. Batteries have a bad habit of "running down."

11 Leaving our real flashlight running for a while lets a lot of ugly chemistry happen in the battery as previously discussed. The result will be an increase in the internal resistance, R_{ir}. Change it to 50 Ω.

12 The result is pretty obvious. Let's check the numbers. Make the necessary readings and calculations to fill in the 50-Ω rows in Tables 2 and 3.

13 Show your three power calculations and the efficiency calculation.

14 There's one column in our data tables that we've neglected. We could have calculated the power dissipated by the bulb using I^2R as we did with the internal resistance. But we didn't know the resistance of the bulb. But we now know the current and voltage drop across the bulb for each internal resistance. Calculate and record R_{bulb} for each trial.

15 Show your bulb resistance calculations.

16 Why did the bulb resistance decrease? Do a little research and see what you can come up with. The bulbs in this virtual apparatus are designed to behave like real bulbs. So just what is it that's affecting the bulb resistance?

B. Simplifying Circuits, Power Dissipation, Power Supplied by a Battery

In the circuit in figure 15, a 12-V battery supplies current to a network of four resistors. If this was a section of a circuit in your car hooked up to your car's 12-V battery, you might want to know what size fuse should be provided to protect it from overload. Or if the 1.0-Ω resistor represented a bulb, you might want to know the proper wattage of the bulb that should be used.

Many students find solving this sort of problem perplexing. This is partly because it can be quite tedious and partly because without direct experience with circuits, it's difficult to see how to visualize a solution. We'll now look at two different circuits. We'll answer a few questions about each one, first using direct measurement from our lab simulations, and then using an algebraic technique that requires that you reduce the circuit step by step to its simplest form and then use these circuits to create the necessary equations to solve for unknowns.

Circuit 1

Figure 15a will be our first circuit. The two tasks are listed below.

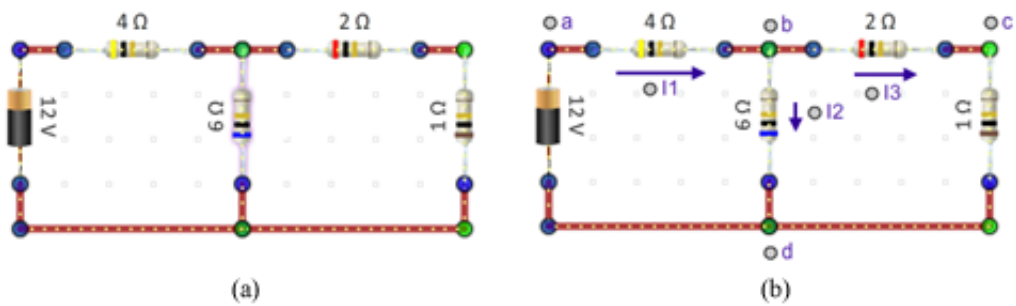

Figure 15: Compound Circuits

Task 1: Determine the current supplied by the battery in order to select the minimum fuse current.

1 Clear your circuit board and build the circuit shown in Figure 15a. Create it in the top left corner of the circuit board and keep it small. Turn on "Values" so that you can see the resistor and battery values.

2 In Figure 15b, four labels, a–d, and three current arrows with labels I_1–I_3 have been added. Add these to your figure.

The current, I_1, passes through the battery and the 4.0-Ω resistor. At point (b), it divides into currents I_2 and I_3. These rejoin at point (d) to become I_1 again. Since I_1 splits to produce I_2 and I_3, the current I_1 would be the largest current in the circuit and the one we'd use to decide on the maximum current value of the fuse.

3 To find I_1, you need to open the circuit in a part of the circuit where that current is flowing and insert an ammeter. Let's use the bottom-left wire to the left of point (d). Remove it and replace it with an ammeter. Record the current I_1.

Task 2: Determine the power dissipated by the 1.0-Ohm resistor.

4 We don't have a power meter, but from equation 2 we know that we need either the current through this resistor or the voltage drop across it to find the power it dissipates. Insert meters into the circuit to measure *each* of these. Remember, an ammeter will replace a section of the circuit that carries the current you wish to measure, while a voltmeter will be attached across the resistor. Record your readings. Then remove the meters.

5 Also calculate and record the power dissipated by the 1.0-Ω resistor.

6 There are three ways to calculate $P_{1.0\ \Omega}$. Show all three calculations.

That was pretty simple, but we had to create a prototype in the lab and that's a bit inconvenient. How could we make the same determinations just from the circuit diagram given that none of the values used above are readily available in the circuit diagram? **In some simple cases, the necessary values can be determined by reducing the circuit step-by-step and drawing successively simpler *equivalent circuits.*** We do this by finding groups of resistors that are either in series or parallel and creating a new diagram with these groups replaced by their *equivalent resistances*. This is repeated until no further simplification is possible. It is essential that each of the diagrams is fully labeled.

Many students find this process puzzling, given that the ultimate use of this collection of circuits is unclear. You can think of it as a process similar to writing down what you know and want to know before beginning to think about how to solve a homework problem. What you're doing is clarifying what you know at the start. Often, after writing down what you initially know, you can see that there are other quantities you can readily find from these initial values. The drawing of equivalent circuits is a similar technique. Let's try it.

But first, let's recall what we mean by the term point in an electric circuit. We use the term "point" to refer to the collection of points along a conductor that are at the same potential. In Figure 15, everything beneath the lower ends of the battery and two resistors is a "point." This is because we assume that our wires have negligible resistance, so there would be no voltage changes as current flows from one point to another in this section of the circuit.

We're interested in replacing groups of resistors that are either in series or parallel. Let's first remind ourselves of the meanings of these two terms.

Two or more resistors between points (a) and (b) are in series if they are connected end to end with no branching along the way so that the current flows through each resistor in succession. The current is the same through each resistor, but the voltage drop across each depends on the current.

$$I_{\text{series}} = I_1 = I_2 = \ldots$$

$$V_{\text{ab}} = I_{\text{s}}R_1 + I_{\text{s}}R_2 + \ldots$$

Two or more resistors between points (a) and (b) are in parallel if they are connected to common end points (a) and (b) with each branch carrying a current that depends on its resistance. The total current between (a) and (b) equals the sum of the currents through all the branches.

$$I_{\text{parallel}} = I_1 + I_2 + \ldots$$

$$V_{\text{ab}} = I_1R_1 = I_2R_2 = \ldots$$

©2013-2014 Advanced Instructional Systems, Inc. and Kentucky Educational Television

NOTE:

Figures 16–19 are used repeatedly in the discussion over the next several pages. To prevent the need for flipping back and forth to see the figures, they are also provided on a single page. You might want to use that copy when asked to add annotations to the figures.

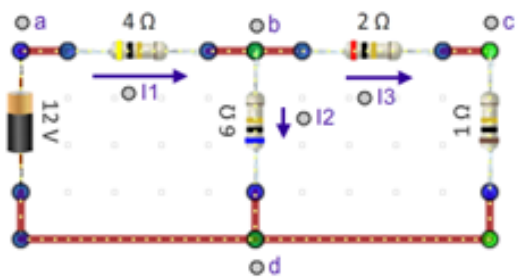

Figure 16: (same as 15(b))

Geometrically, we might say that the 6.0-Ω and 1.0-Ω resistors are in parallel. However, while they do have one common end point, (d), on the other end they are connected to points (b) and (c) which are at opposite ends of the 2.0-Ω resistor. If the 6.0-Ω and 1.0-Ω resistors are in parallel, the potential difference across each, V_{bd} and V_{cd}, should be the same. Let's measure these voltages and see.

7 Attach the negative lead of a voltmeter to point (d). Then attach the positive end to point (b) and record the voltage reading, V_{bd}. Then move the positive lead to point (c) and record the voltage reading, V_{cd}. Remove the meters.

The potential difference between (b) and (d) is not the same as between (c) and (d), so the 6.0-Ω and 1.0-Ω resistors are not in parallel. You would never actually have to make a measurement like this since points (b) and (c) would not be at the same potential if there was any kind of circuit element such as a battery or resistor between them.

Similarly, the 4.0-Ω and 2.0-Ω resistors, while connected-to-end, are not in series because there is a branch between them at (b). So be careful in determining when resistors are in series or parallel. Notice how helpful it is to add these labeled nodes a–d. It's a good habit to develop.

The 2.0-Ω and 1.0-Ω resistors in Figure 16 do meet our definition of series resistors; thus, we can use equation 7 to determine their equivalent resistance and **draw a new circuit** with just the one 3.0-Ω equivalent resistor. This resistor could be anywhere within the right section of the circuit. Be sure to include all labels and current arrows just as in the figure.

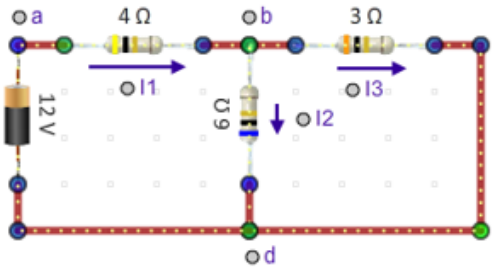

Figure 17

In our new Figure 17, we can see another pair of resistors that can be reduced to one resistance. The 3.0-Ω and 6.0-Ω resistors have common end points at (b) and (d). Thus, they are in parallel.

Note that all the points from the right end of the 3-Ω resistor down and around to the negative terminal of the battery are all at the same potential. They might all be represented by point (d).

Wouldn't the 4.0-Ω and 6.0-Ω resistors be in parallel between points (b) and (d) too? No! The battery is in one of these branches. We must have only resistors in the parallel or series circuits that we want to simplify.

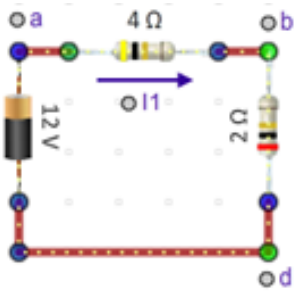

Figure 18

We can create a new circuit in Figure 18 with one 2.0-Ω resistor between points (b) and (d) that is equivalent to the parallel 3-Ω and 6-Ω resistors. The 2.0-Ω value of that resistor is given by equation 8.

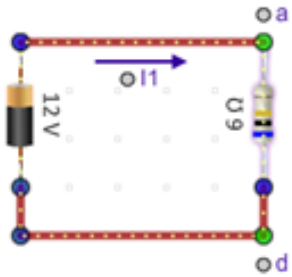

Figure 19

Finally, we can see that the 4.0-Ω and 2.0-Ω resistors in Figure 18 are in series between points (a) and (d). Their equivalent resistance is 6.0 Ω. This gives us our final equivalent circuit.

©2013-2014 Advanced Instructional Systems, Inc. and Kentucky Educational Television

Err. That was interesting but what were we doing? We were looking for a way to

- determine the current supplied by the battery in order to select the proper fuse.
- determine the power dissipated by the 1.0-Ohm resistor, $P_{1.0\ \Omega}$.

And we want to do this without having access to the actual circuit. That is, we'll have to derive the data we need from the four circuit diagrams we've created.

8 First, we want to determine the current supplied by the battery in order to select an appropriate fuse to protect the circuit.

We've called that current I_1. I_1 appears in all four circuits. The simplest place to find it would be Figure 19. The battery produces a potential difference V_{ad} between points (a) and (d). From Figure 19, we know that the resistance between those two points is just 6.0 Ω. So with Ohm's Law, we can calculate the current I_1.

$$\begin{aligned} V_{\text{ad}} &= I_1 \times 6.0\ \Omega \\ I_1 &= \frac{V_{\text{ad}}}{6.0\ \Omega} = \frac{12\ \text{V}}{6.0\ \Omega} \\ I_1 &= 2.0\ \text{A} \end{aligned}$$

This is the same as the result we found experimentally. Now you can see why we've created these circuits. I_1 can't be found from the original circuit.

Write "= 2.0 A" beside each "I_1" in the four figures on your printed copy of the lab.

9 Now we want to determine the power dissipated by the 1.0-Ω resistor, $P_{1.0\ \Omega}$.

- To do that, we probably need to find either the current through it or the voltage drop across it. Let's do both. Look at the four circuit diagrams.
- What's the simplest diagram that includes the 1.0-Ω resistor?
- What labels would you give to the current through and voltage drop across this resistor?

We're looking for I_3 and V_{cd}. This is where it gets interesting. We now have to go hunting for a solution.

Add "= ?" beside each "I_3" and "V_{cd} = ?" beside the 1-Ω resistor everywhere it appears on these pages.

From the first question, we know that

$$I_1 = 2.0\ \text{A}.$$

How could we use this to find I_3?

At point b, the current I_1 splits into two currents, so, using Kirchhoff's Point Rule, we know that

$$I_1 = I_2 + I_3,$$

so $\boldsymbol{I_3 = I_1 - I_2}$**. Can we find** $\boldsymbol{I_2}$**?**

I_2 is the current through the 6.0-Ω resistor and the voltage drop across it is V_{bd}. **How could we find** $\boldsymbol{V_{\text{bd}}}$**?**

In Figure 18, I_1 is the current flowing through the 2.0-Ω resistor between points (b) and (d). So we can use Ohm's Law to calculate the voltage V_{bd}.

$$V_{\text{bd}} = I_1 \times 2.0\ \Omega = 2.0\ \text{A} \times 2.0\ \Omega = 4.0\ \text{V}$$

Add that to your figures.

Going back to Figure 17, we can now find I_2.

$$\begin{aligned} I_2 &= \frac{V_{\text{bd}}}{6.0\ \Omega} = \frac{4.0\ \text{V}}{6.0\ \Omega} \\ I_2 &= 0.67\ \text{A} \end{aligned}$$

Add that to your figures.

We can now find I_3.

$$\begin{aligned} I_3 &= I_1 - I_2 = 2.0\ \text{A} - 0.67\ \text{A} \\ I_3 &= 1.33\ \text{A} \end{aligned}$$

So,

$$\begin{aligned} P_{1.0\ \Omega} &= I_3^2 \times 1.0\ \Omega \\ P_{1.0\ \Omega} &= (1.33\ \text{A})^2 \times 1.0\ \Omega \\ P_{1.0\ \Omega} &= 1.8\ \text{W} \end{aligned}$$

which was our experimental result.

We also wanted to find $P_{1.0\ \Omega}$ from the voltage across that resistor. From Figure 16, we'd call that V_{cd}.

This is just the voltage drop across the 1.0-Ω resistor. Since we know the current through it, I_3, we can calculate the voltage drop across it, V_{cd}.

$$
\begin{aligned}
V_{\text{cd}} &= I_3 \times 1.0\ \Omega = 1.33\ \text{A} \times 1.0\ \Omega \\
V_{\text{cd}} &= 1.33\ \text{V, so} \\
P_{1.0\ \Omega} &= \frac{{V_{\text{cd}}}^2}{1.0\ \Omega} = \frac{(1.33\ \text{V})^2}{1.0\ \Omega} \\
P_{1.0\ \Omega} &= 1.8\ \text{W}
\end{aligned}
$$

which was again our experimental result.

Whew! That was a lot of work. Hopefully you're now a believer in carefully documenting what you know and want to know.

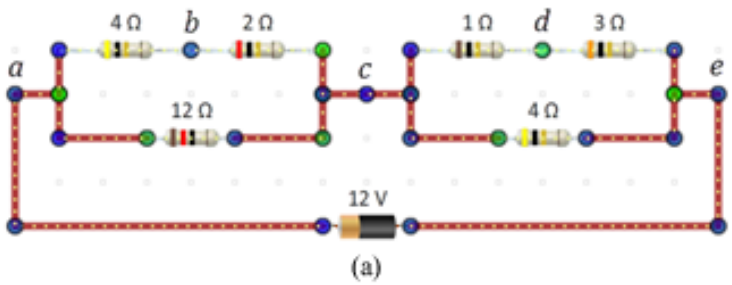

Figure 20

Circuit 2

It's your turn now. You'll work with the circuit below in Figure 20.

Your task is to determine the power dissipated by each of the two 4-Ω resistors. You'll find the power dissipated by the left one, $P_{4\ \Omega\ \text{left}}$, by measurements taken from the apparatus. You'll find $P_{4\ \Omega\ \text{right}}$ using algebra.

1 Near the top left corner of the circuit board, construct the circuit shown in Figure 20. Include the five labels a–e.

2 Add and label current arrows for the battery current (labeled I) and for each of the four parallel branches.

Label the two currents on the left I_1 (top) and I_2 (bottom). Similarly label the two on the right I_3, and I_4. Add arrows to indicate the direction of each current.

On the circuit board add three more circuits to reduce the circuit in stages described below. Include any of the circuit labels (a–e) that exist in the successive circuits. (All except (a) and (e) will eventually disappear.) Also include any previously named currents that remain.

- **a** Simplify each of the two series sections into single resistors to create Circuit 20b.
- **b** Simplify each of the two resulting parallel sections into single resistors to create Circuit 20c.
- **c** Simplify the remaining two resistors into a single resistor to create Circuit 20d.

4 Take a Screenshot of the full circuit board showing all four circuits and upload it as "DC_Circuit_2.png".

5 Determine the power dissipated by the 4-Ω resistor in the left-hand circuit by adding either an ammeter or a voltmeter to the circuit. Use the reading from that meter in calculating the power, $P_{4\ \Omega\ \text{left}}$.

6 Show your calculations.

Determine the power dissipated by the 4-Ω resistor in the right-hand circuit, $P_{4\ \Omega\ \text{right}}$, using algebra. Show the following calculations. (Feel free to check your work using meters.)

7 Determine the battery current, I.

$I =$ _____ A

8 Determine the voltage drop, V_{ce}.

$V_{\text{ce}} =$ _____ V

9 What is the voltage drop across the, 4-Ω resistor in the right-hand circuit, $V_{4\ \Omega\ \text{right}}$?

$V_{4\ \Omega\ \text{right}} =$ _____ V

10 Calculate the power dissipated by the 4-Ω resistor in the right-hand circuit, $P_{4\ \Omega\ \text{right}}$.

$P_{4\ \Omega\ \text{right}} =$ _____ W

11 Show your calculations for 7–10.

©2013-2014 Advanced Instructional Systems, Inc. and Kentucky Educational Television